© www.everything-ladybug.com

Connect a line from the group of ladybugs to the number that matches how many there are in each group.

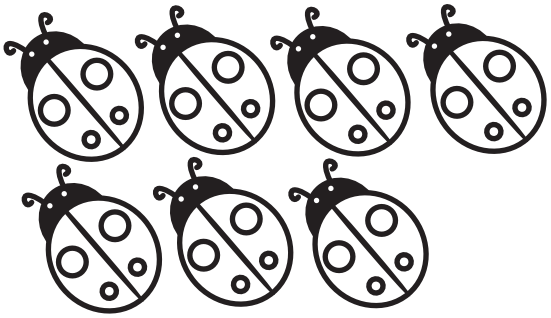

7

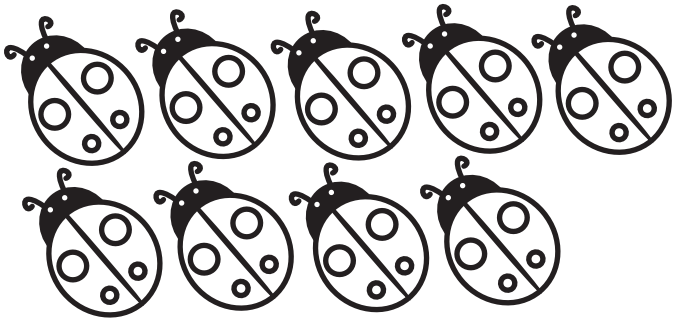

10

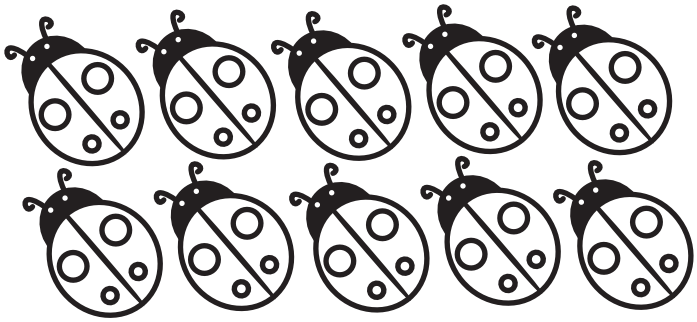

9